_____

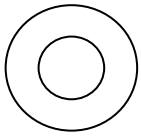

B

_____

_____

P = _____ N = _____ E = _____

O Solid O Liquid O Gas

B

_____

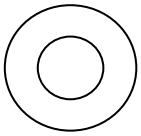

Li

_____

_____

P = _____ N = _____ E = _____

O Solid O Liquid O Gas

Li

_____

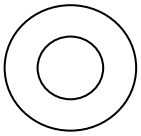

Ne

_____

_____

P = _____ N = _____ E = _____

O Solid O Liquid O Gas

Ne

_____

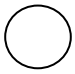

He

_____

_____

P = _____ N = _____ E = _____

O Solid O Liquid O Gas

He

_____

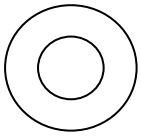

C

_____

_____

P = _____ N = _____ E = _____

O Solid O Liquid O Gas

C

_____

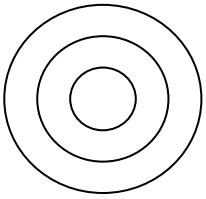

P

_____

_____

P = _____ N = _____ E = _____

O Solid O Liquid O Gas

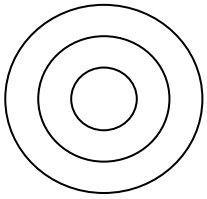

P

_____

S

_____

_____

P = _____ N = _____ E = _____

O Solid O Liquid O Gas

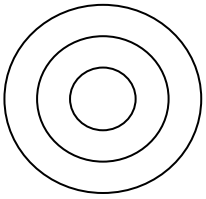

S

_____

Mg

_____

_____

P = _____ N = _____ E = _____

O Solid O Liquid O Gas

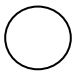

Mg

_____

H

_____

_____

P = _____ N = _____ E = _____

O Solid O Liquid O Gas

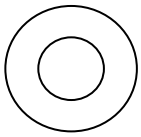

H

_____

N

_____

_____

P = _____ N = _____ E = _____

O Solid O Liquid O Gas

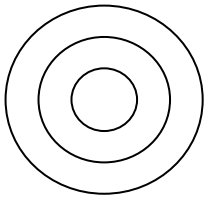

N

_____

Al

_____

_____

P = _____ N = _____ E = _____

O Solid O Liquid O Gas

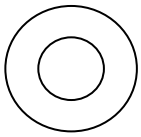

Al

_____

F

_____

_____

P = _____ N = _____ E = _____

O Solid O Liquid O Gas

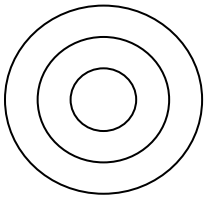

F

_____

Ar

_____

_____

P = _____ N = _____ E = _____

O Solid O Liquid O Gas

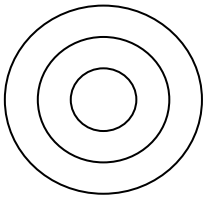

Ar

_____

Si

_____

_____

P = _____ N = _____ E = _____

O Solid O Liquid O Gas

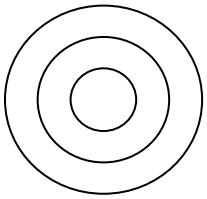

Si

_____

Na

_____

_____

P = _____ N = _____ E = _____

O Solid O Liquid O Gas

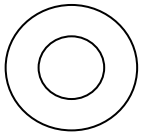

Na

_____

Be

_____

_____

P = _____ N = _____ E = _____

O Solid O Liquid O Gas

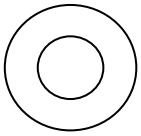

Be

_____

O

_____

_____

P = _____ N = _____ E = _____

O Solid O Liquid O Gas

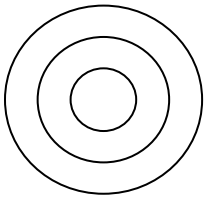

O

_____

Cl

_____

_____

P = _____ N = _____ E = _____

O Solid O Liquid O Gas

Cl